Revision- PHG 112

1- **In a tabular form, suggest a drug (<u>name</u>, <u>part used,</u> <u>active constituent</u> and <u>chemical test</u>) used for the treatment of each of the following symptoms**

2- **Correct the underline word in each sentence by a suitable term**

3- **Suggest the appropriate term (words) used to indicate each of the following statements**

4- Justify(rationalize) each of the following statements:

5-

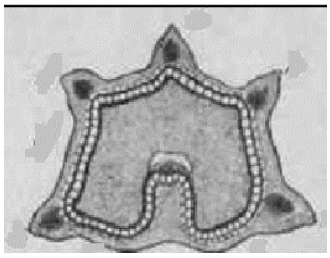

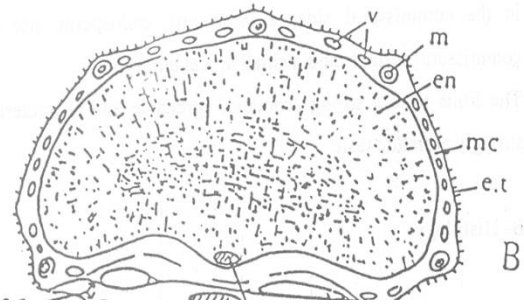

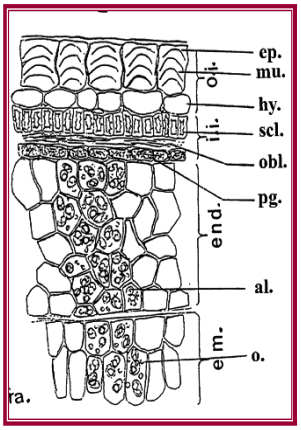

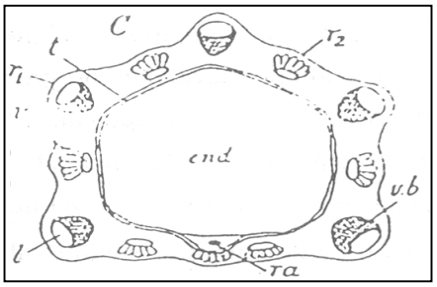

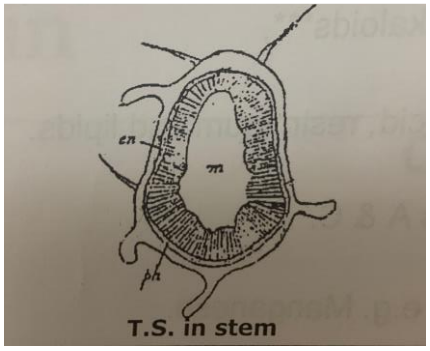

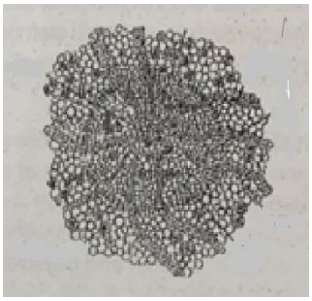

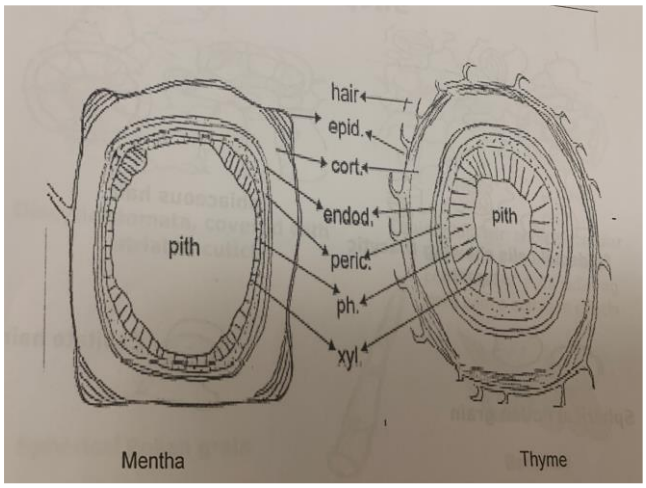

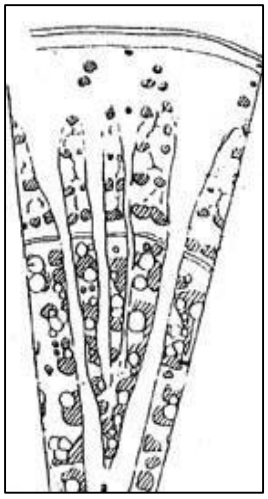

Label the following T.S and identify the corresponding drug

6- Identify the following key elements, and answer the given questions

Powders: Linseed- foenugreek- anise- mentha- lobelia- thyme- cannabis- ginger- liquorice- rhubarb

7- Compare between each pair of the following.

Ammi visnaga and Ammi majus (active constituents & uses)

Lobelia and mentha (active constituents & uses)……..

8-Match Column A with the appropriate statements from columns B & C. Re-write Column A with the chosen answers in your answer paper